Bài 4

SO SÁNH SỐ

(Tiết 2)

BÉ HƠN, DẤU <

BÉ HƠN, DẤU <

Khám phá

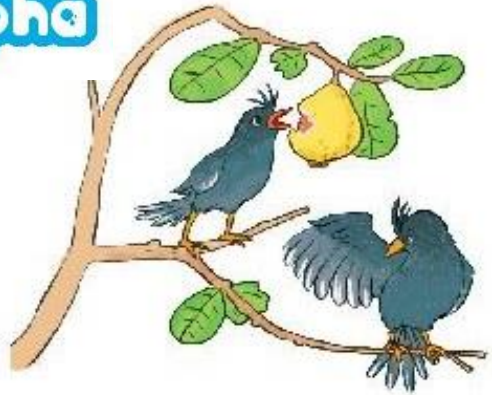

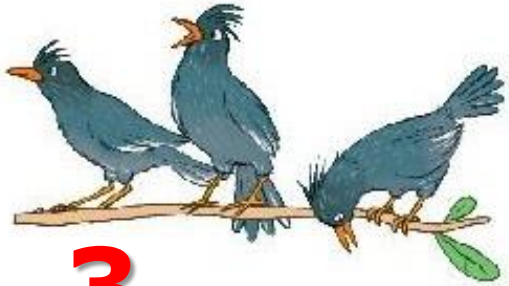

2 < 3

Hai **bé hơn** ba

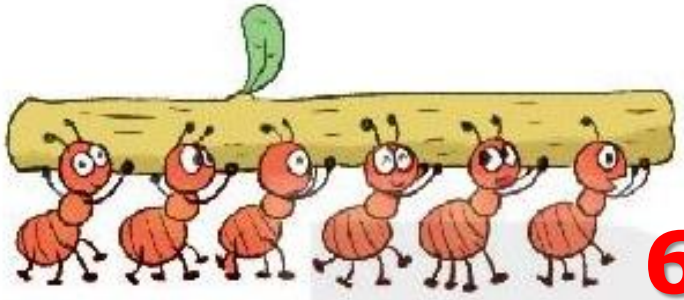

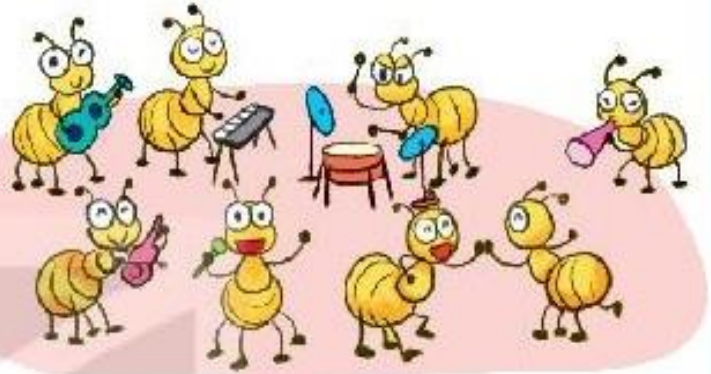

6 < 8

Sáu **bé hơn** tám

BÉ HƠN, DẤU <

hoạt động

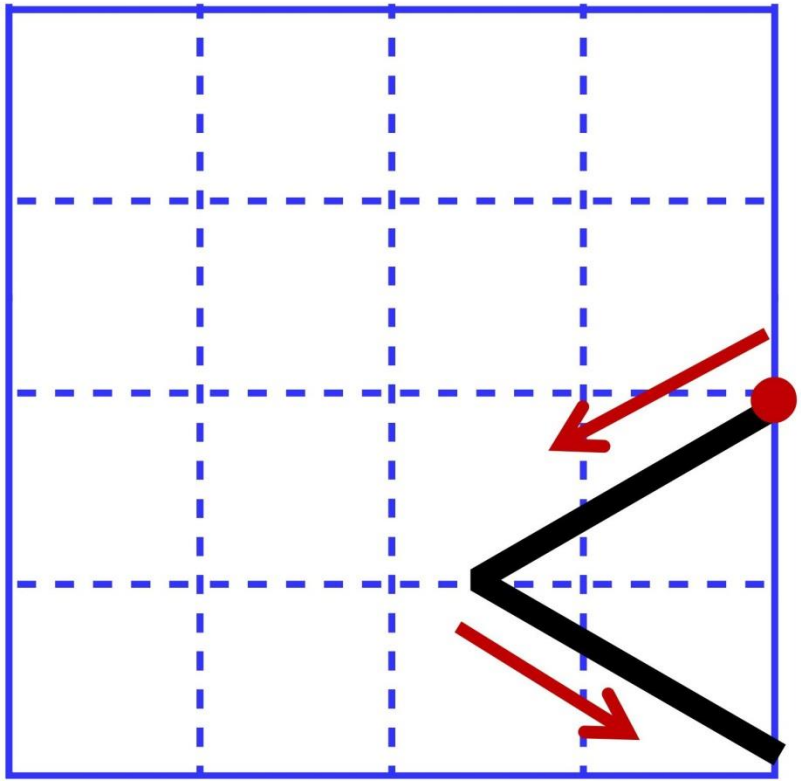

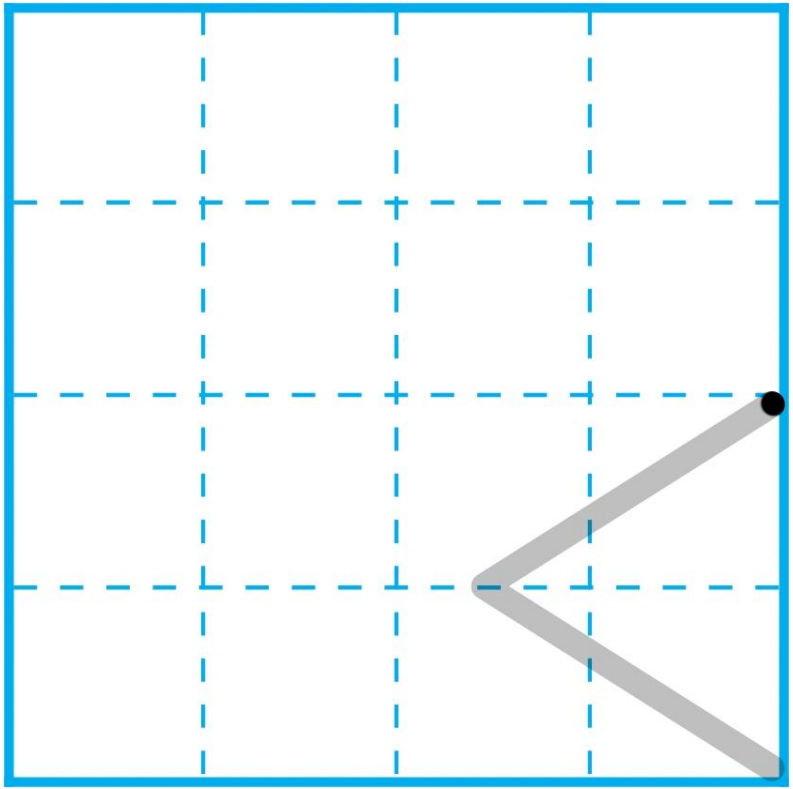

1 Tập viết dấu < .

BÉ HƠN , DẤU <

hoạt động

2

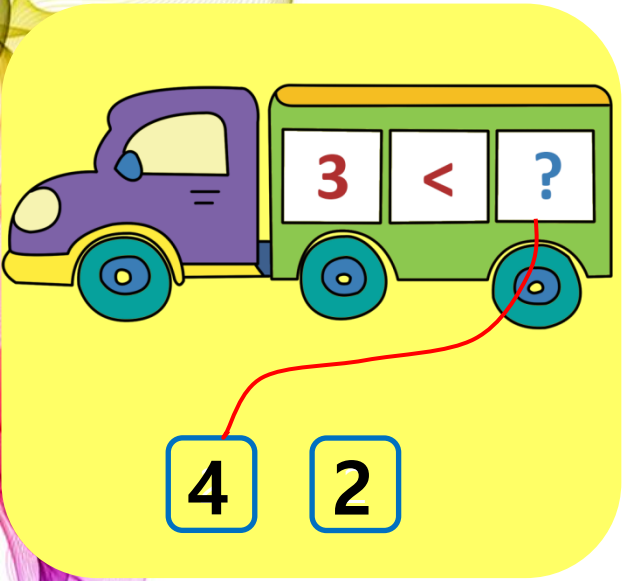

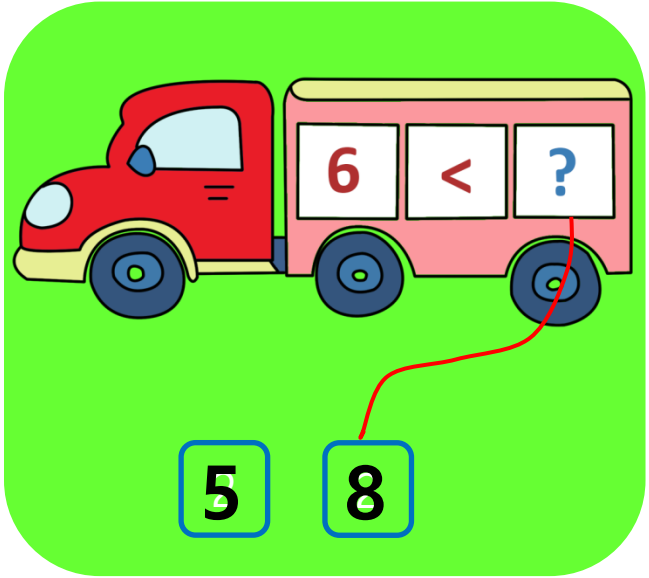

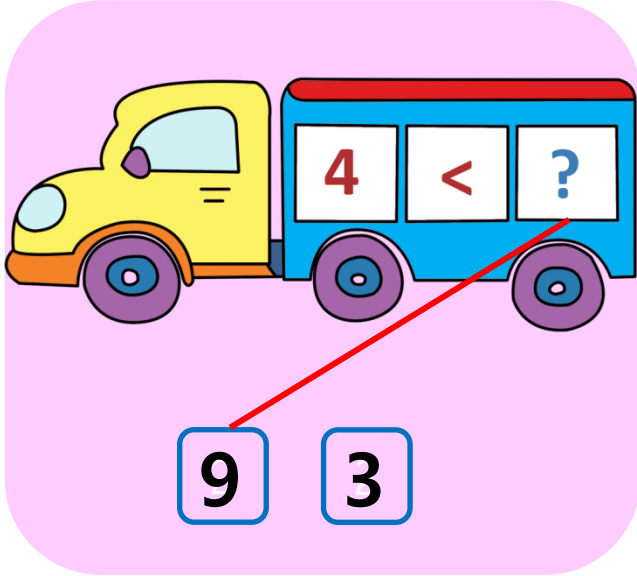

Tìm số thích hợp.

3 So sánh (theo mẫu).

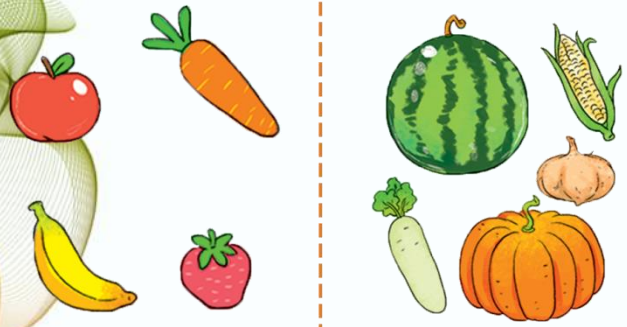

4 < 5

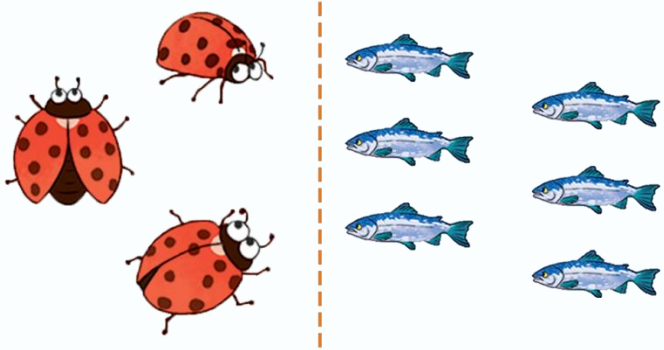

? ? ?

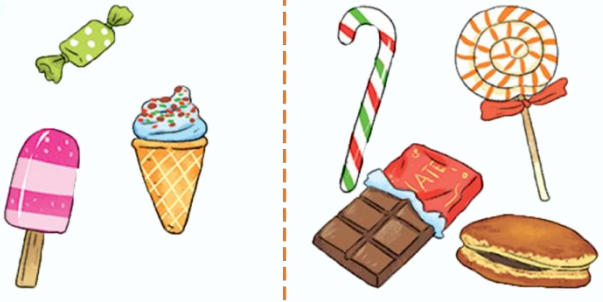

? ? ?

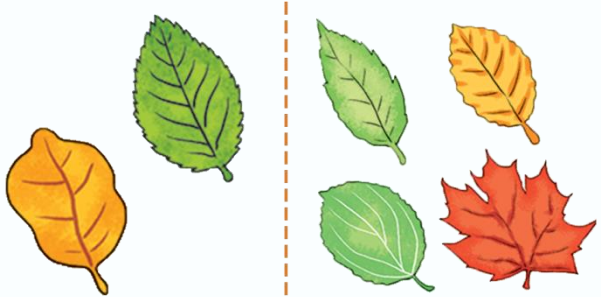

? ? ?

3 So sánh (theo mẫu).

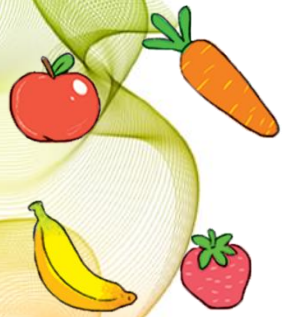

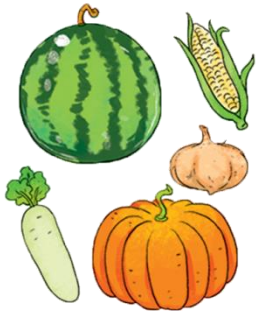

4 < 5

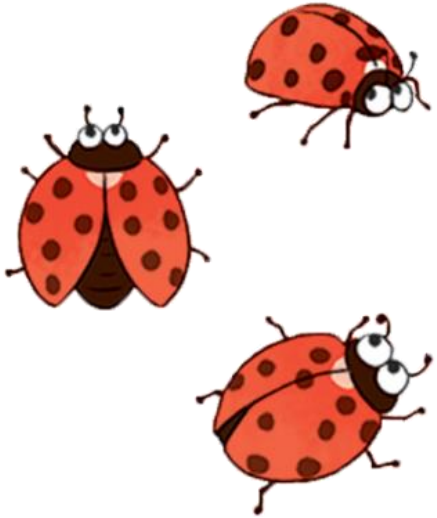

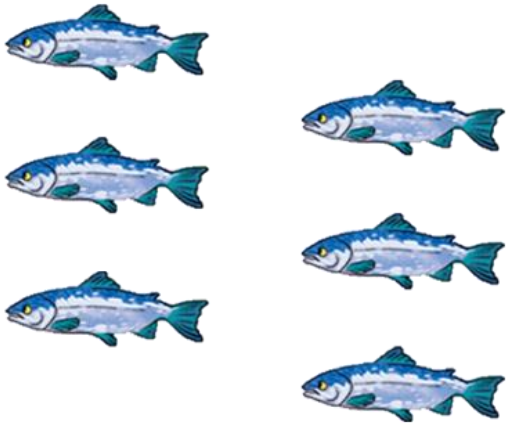

3 ? 6

3 So sánh (theo mẫu).

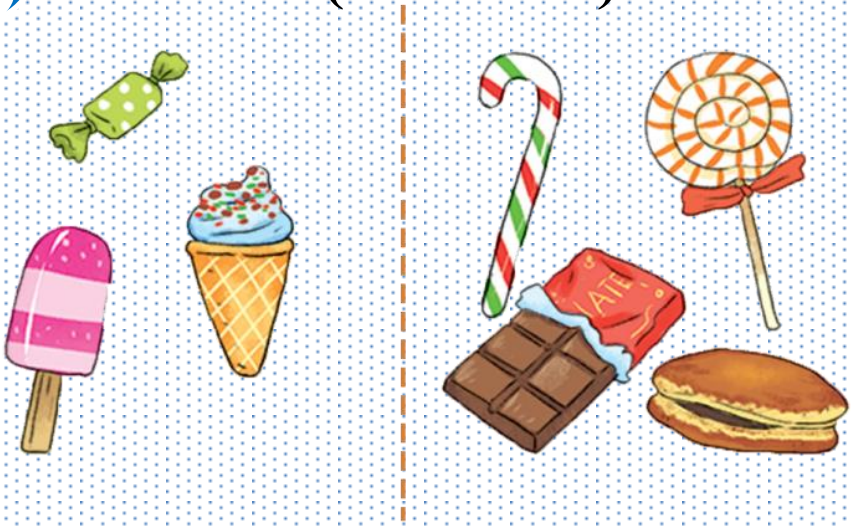

3 ? 4

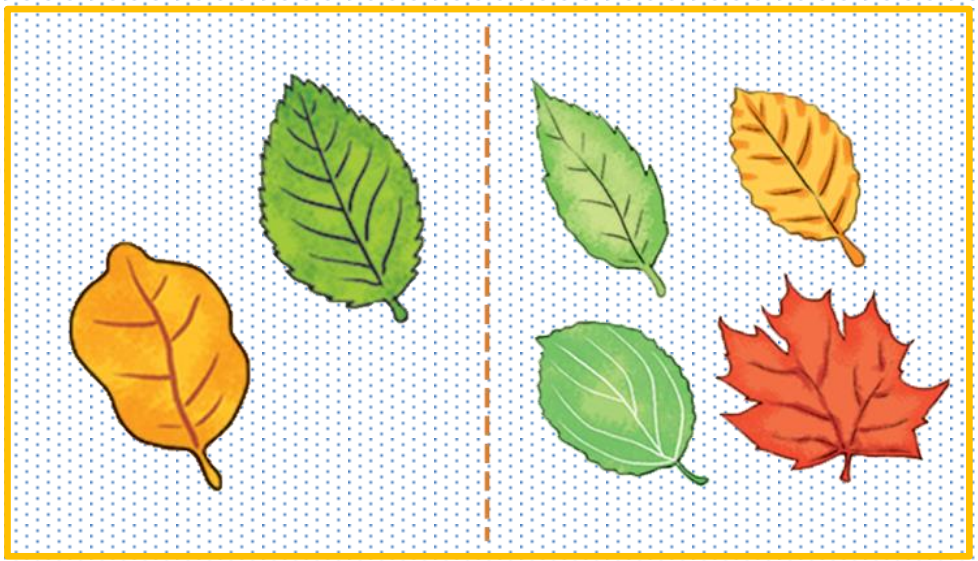

2 ? 4

4

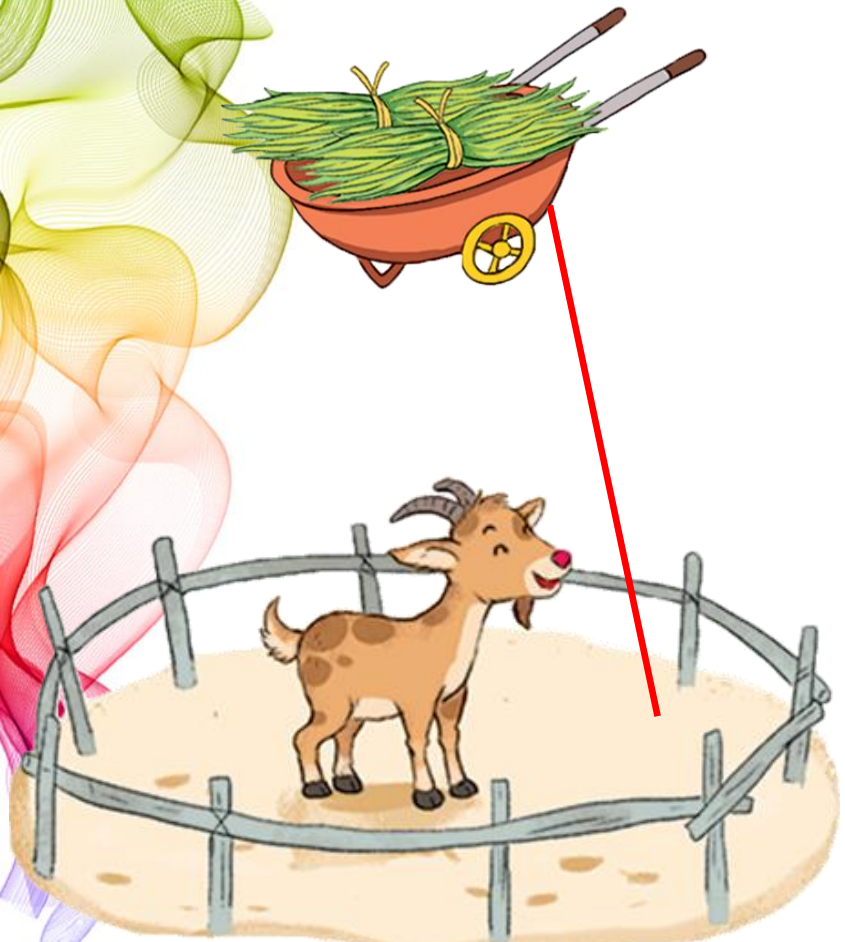

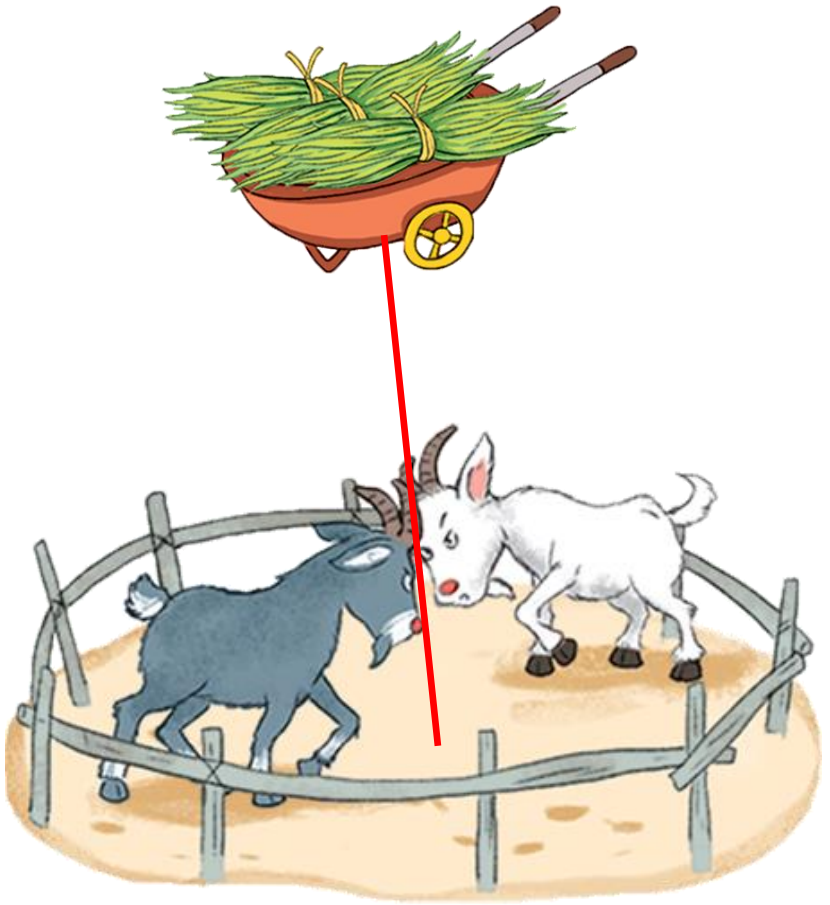

Cho mỗi chuồng một xe cỏ để số dê trong chuồng ít hơn số bó cỏ.